6 – 5 6 – 7 0 – 5 -4 – 5 4 – 9 9 – 4

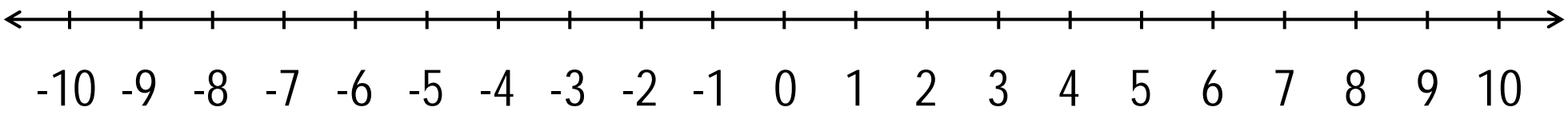

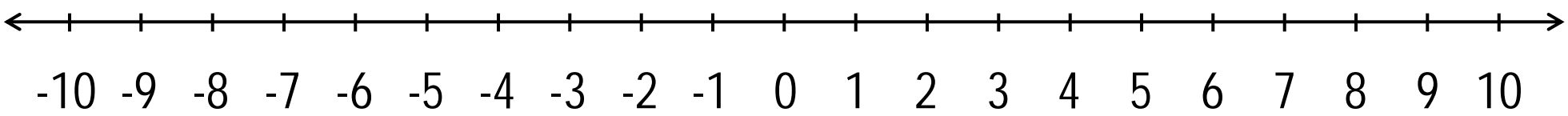

What number do you subtract from 5 to get -2?

Note: 5 – 7 = -2

$5 - x = -2$

What number do you subtract from -3 to get -8?

Note: -3 – 5 = -8

-3 – x = -8

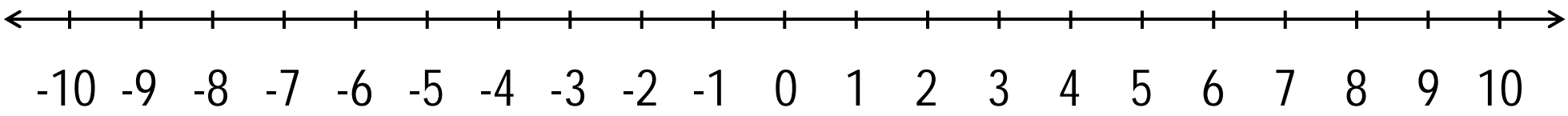